Count & Match

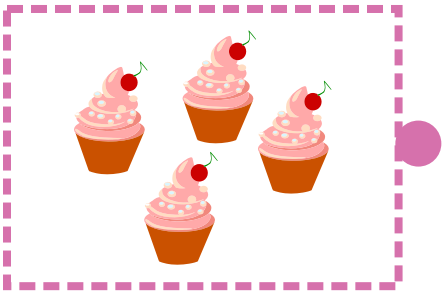

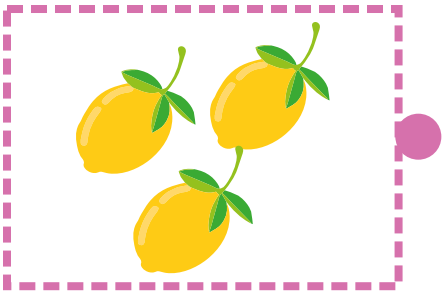

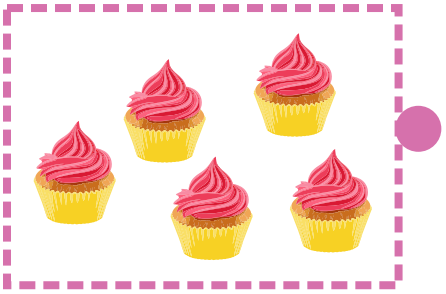

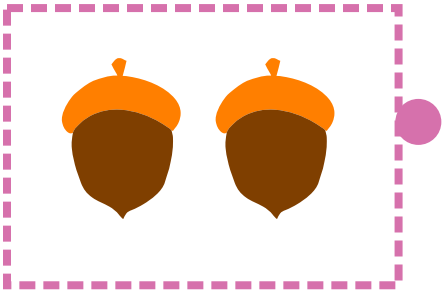

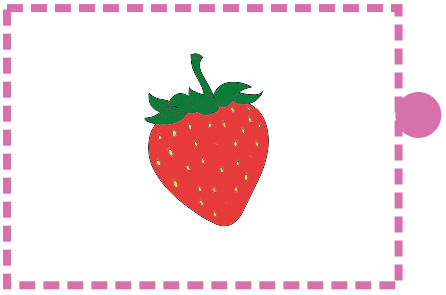

Count the objects in each set and match with the correct number

1

2

3

4

5

Answer key

Count & Match

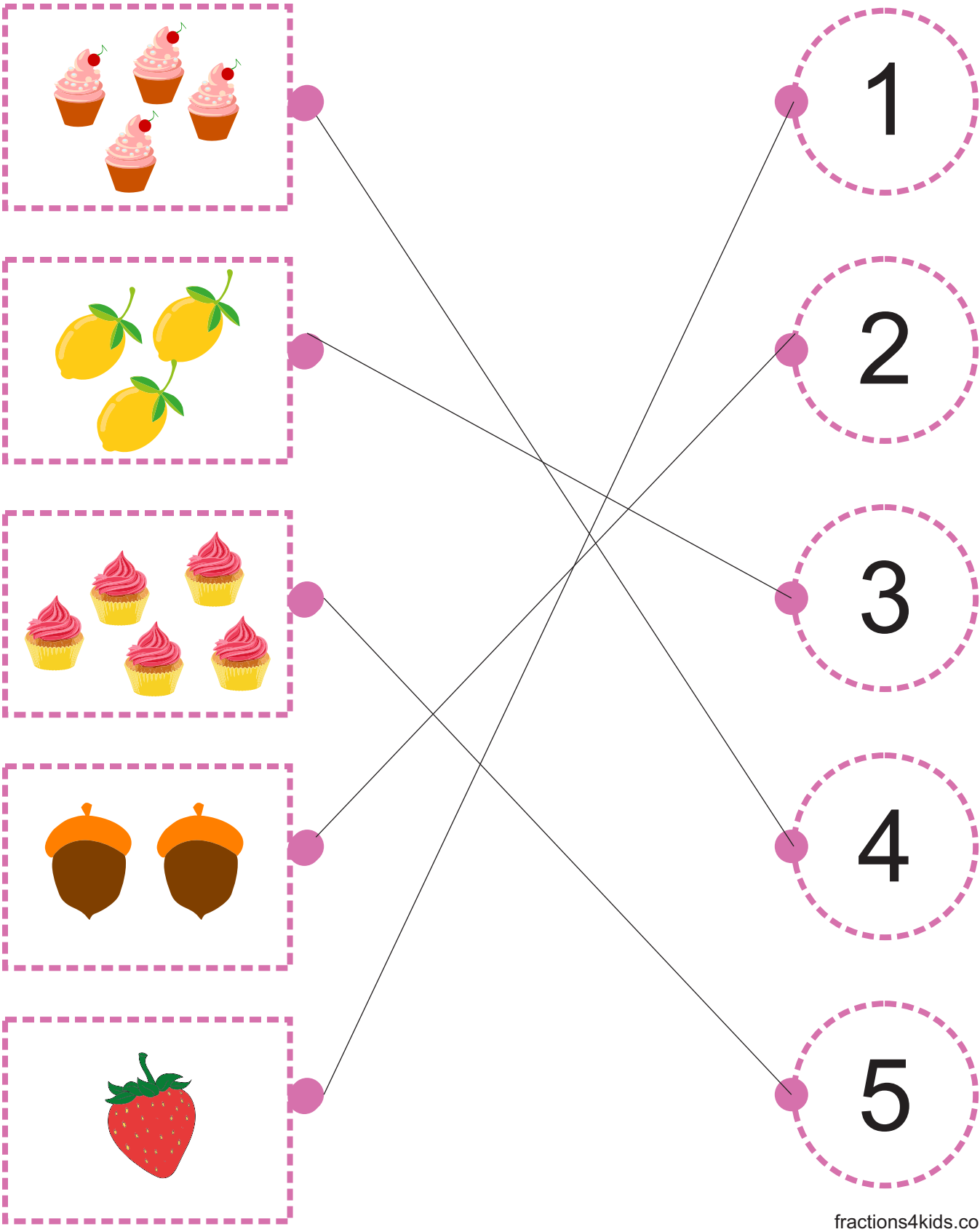

Count the objects in each set and match with the correct number